INDIAN SCHOOL AL WADI AL KABIR

DEPARTMENT OF MATHEMATICS (2023-2024)

TOPIC: TIME **REVISION WORKSHEET**

RESOURCE PERSON: Mrs. Mini Henry

NAME: _____CLASS: III SEC: _____ DATE: _____

Read the instructions and do as directed.

I.

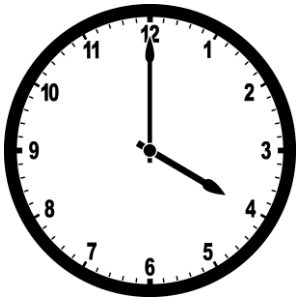

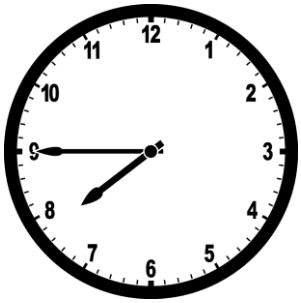

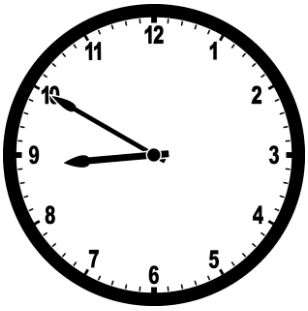

Observe the pictures of the clocks given below and write the time shown by them in the respective boxes.

II. The start time and end time of two different activities done by Sania are given below in the table. How long did she take to complete each activity?

Start Time	End Time	How long?
1. 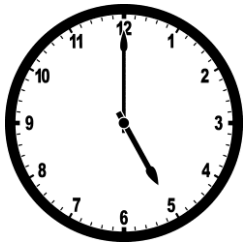	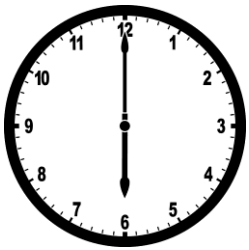	
2. 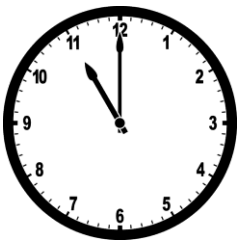	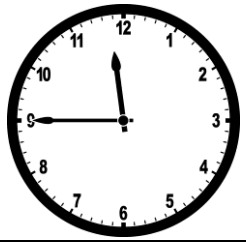	

III. Write the time.

1. 3 hours before 8:30 _____
2. 2 hours after 1:00 _____
3. _____ minutes before 4:30 is 4:00
4. _____ hours before 2:15 is 12:15
5. 60 minutes after 3:00 is _____

IV. Write the correct time with a.m. or p.m.

1. Alan went out to see the stars at 8:00. ☐
2. Eric watched a movie at 7:00 in the evening. ☐
3. Mom went shopping at 11:00 in the morning. ☐
4. Morning recess at school is at 10:00. ☐
5. We eat pancakes for breakfast at 6:30. ☐

V. Fill in the blanks with the correct answer.

1. 1 hour has _____ minutes.
2. Half an hour is the same as _____ minutes.
3. The _____ hand of the clock takes 12 hours to go around the clock face once.
4. There are _____ days in a leap year.
5. There are _____ hours in a day.